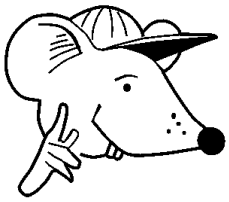

MATHEMATICS

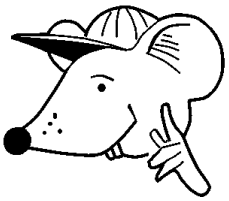

Y2 Addition and Subtraction

2250

Understand that more than two numbers can be added together.

Equipment

Paper, pencil.
Number line.

MathSphere

© MathSphere www.mathsphere.co.uk

© MathSphere www.mathsphere.co.uk

Concepts

In year 1 children will meet addition of three numbers totalling up to 10.

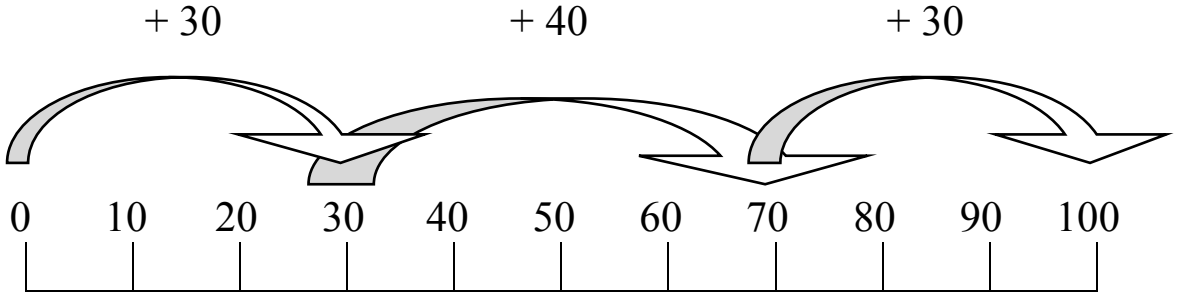

In year 2 the totals will increase up to 100, when using apparatus. At first totals up to 20 can be explored and later whole tens up to 100 as shown in the diagram below.

For example:

30 + 40 + 30 = 100

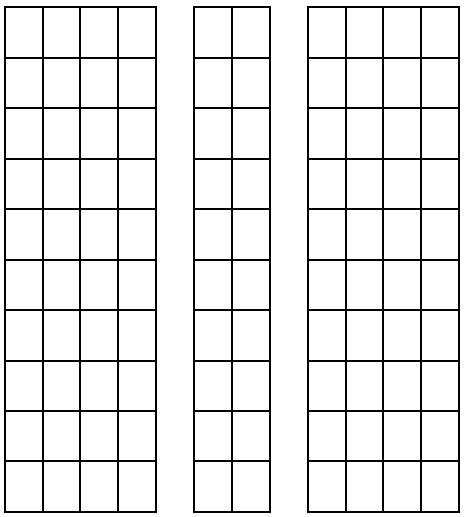

Other very useful ways include using bricks or unifix and finding three sets of rods or sets of ten which make100

e.g. 4 ten rods + 2 ten rods + 4 ten rods

40 + 20 + 40 = 100

© MathSphere www.mathsphere.co.uk

Three hops to twenty

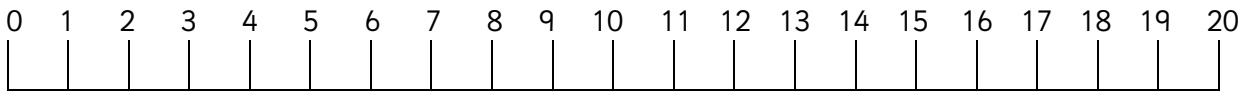

Take 3 hops along these number lines to make 20.

1.

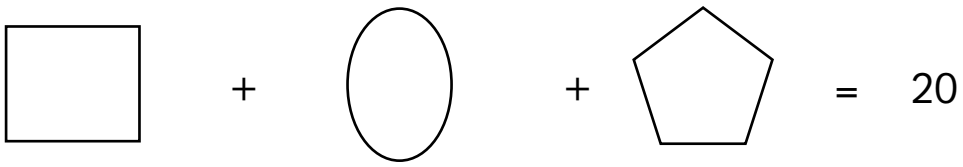

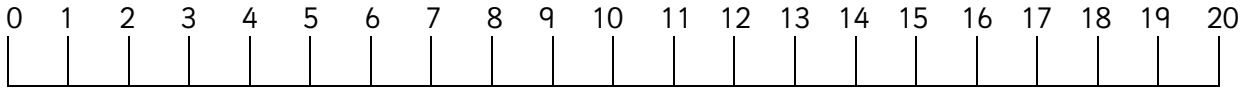

2.

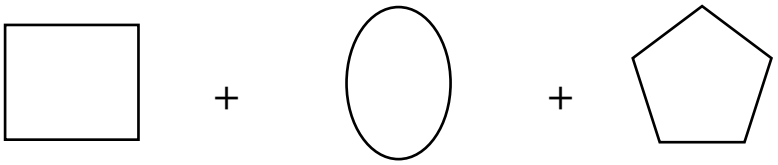

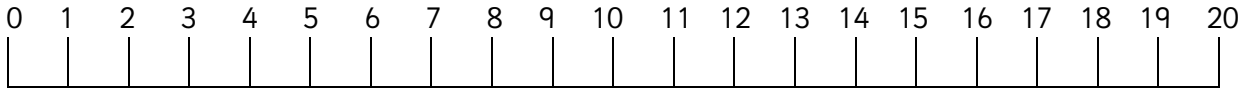

3.

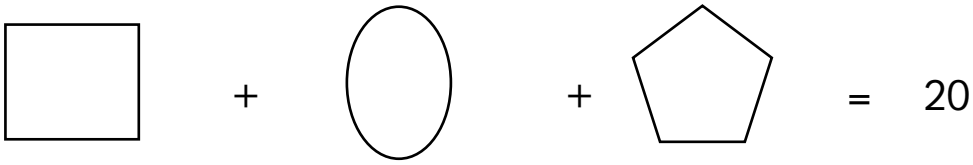

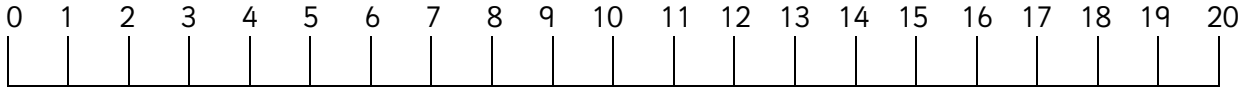

4.

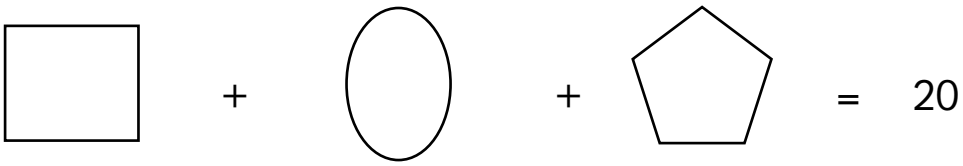

© MathSphere www.mathsphere.co.uk

How many ways?

How many ways can you make 20 by adding three numbers?

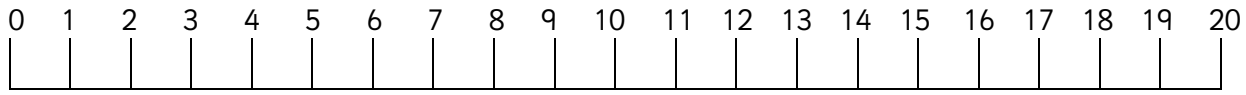

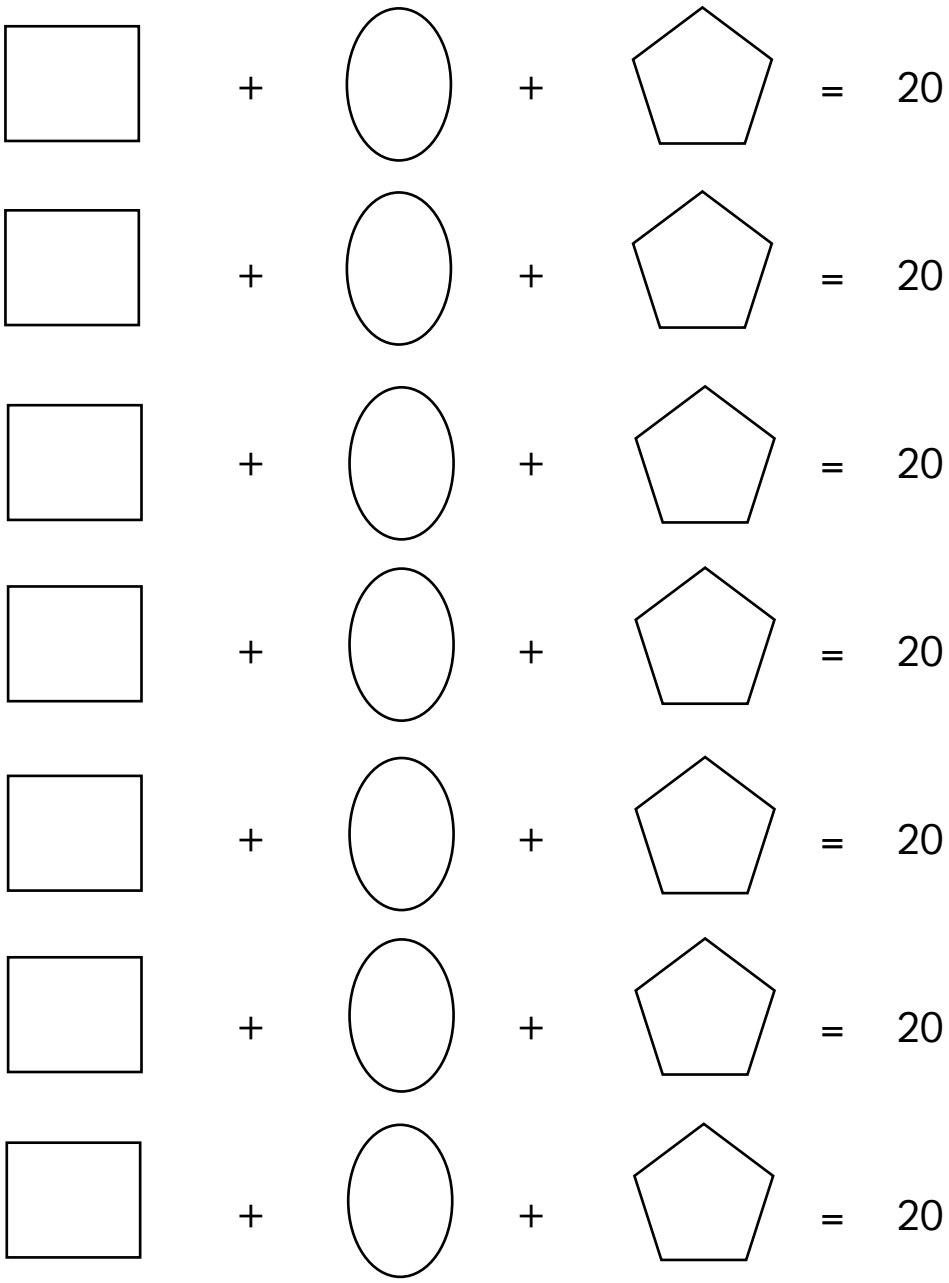

© MathSphere www.mathsphere.co.uk

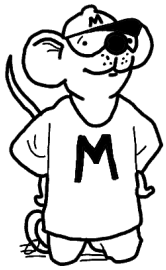

Find the missing number to make the number sentences true.

0 1 2 3 4 5 6 7 8 9 10 11 12 13 14 15 16 17 18 19 20

1. 4 + 5 + ☐ = 20

2. 5 + 2 + ☐ = 20

3. 6 + 6 + ☐ = 20

4. 7 + 5 + ☐ = 20

5. 8 + 6 + ☐ = 20

6. 9 + 4 + ☐ = 20

7. 7 + 6 + ☐ = 20

8. 4 + 9 + ☐ = 20

© MathSphere www.mathsphere.co.uk

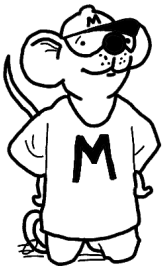

Find the missing number to make the number sentences true.

0 1 2 3 4 5 6 7 8 9 10 11 12 13 14 15 16 17 18 19 20

1. 11 + 3 + ☐ = 20

2. 12 + 3 + ☐ = 20

3. 10 + 5 + ☐ = 20

4. 14 + 2 + ☐ = 20

5. 11 + 1 + ☐ = 20

6. 13 + 4 + ☐ = 20

7. 12 + 5 + ☐ = 20

8. 10 + 7 + ☐ = 20

© MathSphere www.mathsphere.co.uk

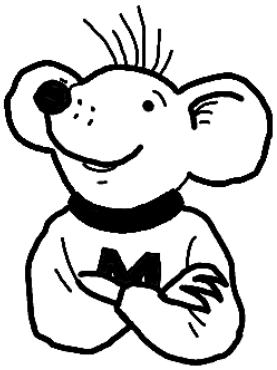

Try doing these sums.
They are all adding three numbers.
Look out for numbers that make ten when you add them:

eg 2 + 8 or 4 + 6

1. 4 + 5 + 6 = ☐
2. 4 + 6 + 8 = ☐
3. 3 + 5 + 7 = ☐
4. 2 + 4 + 8 = ☐
5. 7 + 1 + 5 = ☐
6. 8 + 3 + 4 = ☐
7. 1 + 6 + 9 = ☐
8. 7 + 2 + 3 = ☐
9. 5 + 5 + 5 = ☐
10. 9 + 4 + 1 = ☐
11. 6 + 6 + 4 = ☐
12. 8 + 6 + 2 = ☐

© MathSphere www.mathsphere.co.uk

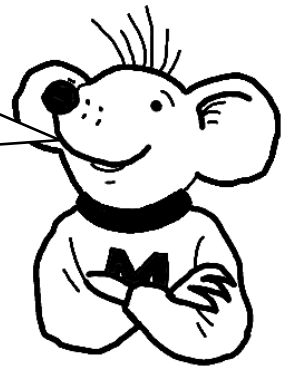

Try doing these sums.
They are all adding three numbers.
Look out for numbers that make ten when you add them:

eg 3 + 7 or 5 + 5

1. 5 + 6 + 7 = ☐
2. 3 + 7 + 9 = ☐
3. 4 + 6 + 8 = ☐
4. 3 + 5 + 7 = ☐
5. 8 + 2 + 6 = ☐
6. 9 + 2 + 3 = ☐
7. 2 + 8 + 9 = ☐
8. 8 + 1 + 9 = ☐
9. 6 + 5 + 5 = ☐
10. 8 + 9 + 1 = ☐
11. 7 + 6 + 4 = ☐
12. 9 + 6 + 4 = ☐

© MathSphere www.mathsphere.co.uk

Adding three numbers

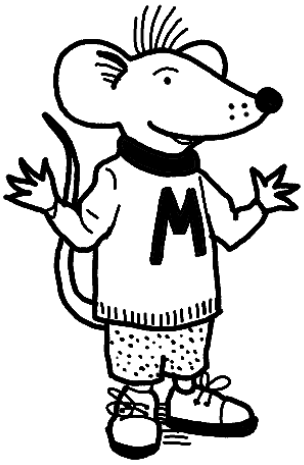

6 8 5 4

Take any three numbers.
Add them up.
What different totals can you make?

0 1 2 3 4 5 6 7 8 9 10 11 12 13 14 15 16 17 18 19 20

© MathSphere www.mathsphere.co.uk

Adding three numbers

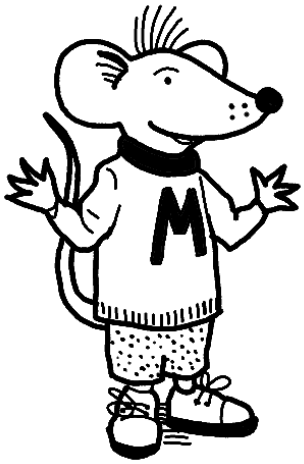

9 5 8 7

Take any three numbers.
Add them up.
What different totals can you make?

0	1	2	3	4	5	6	7	8	9	10
11	12	13	14	15	16	17	18	19	20	
21	22	23	24	25	26	27	28	29	30	

© MathSphere www.mathsphere.co.uk

Adding three numbers

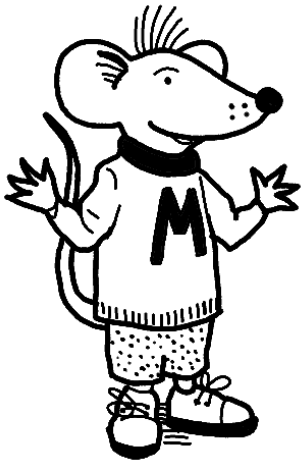

4 9 6 8

Take any three numbers.
Add them up.
What different totals can you make?

0	1	2	3	4	5	6	7	8	9	10
11	12	13	14	15	16	17	18	19	20	
21	22	23	24	25	26	27	28	29	30	

© MathSphere www.mathsphere.co.uk

Adding three numbers

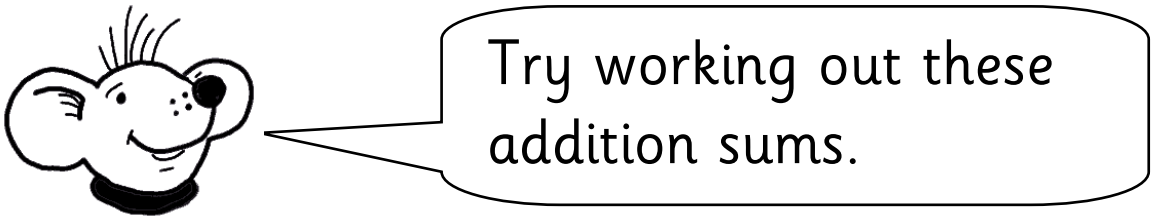

1. What is the sum of 2, 4 and 8 ?
2. What is the sum of 5, 6 and 9 ?
3. Add 5, 2 and 8.
4. Add 7, 5 and 6.
5. Find the total of 4, 9 and 8.
6. Find the total of 9, 8 and 8.
7. How many altogether are 7, 6 and 8 ?
8. How many altogether are 8, 9 and 5 ?

© MathSphere www.mathsphere.co.uk

Adding three numbers

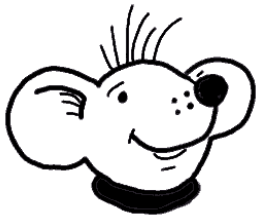

Try working out these addition sums.

1. What is the sum of 3, 5 and 7 ?

2. What is the sum of 4, 7 and 10 ?

3. Add 6, 6 and 9.

4. Add 8, 5 and 11.

5. Find the total of 6, 12 and 8.

6. Find the total of 8, 8 and 12.

7. How many altogether are 3, 17 and 8 ?

8. How many altogether are 4, 14 and 6 ?

© MathSphere www.mathsphere.co.uk

Make 100

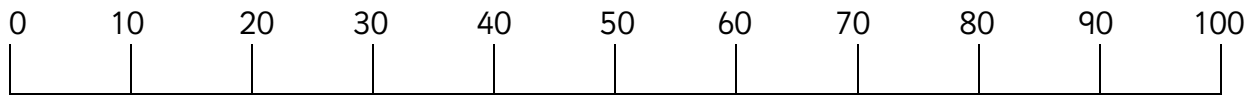

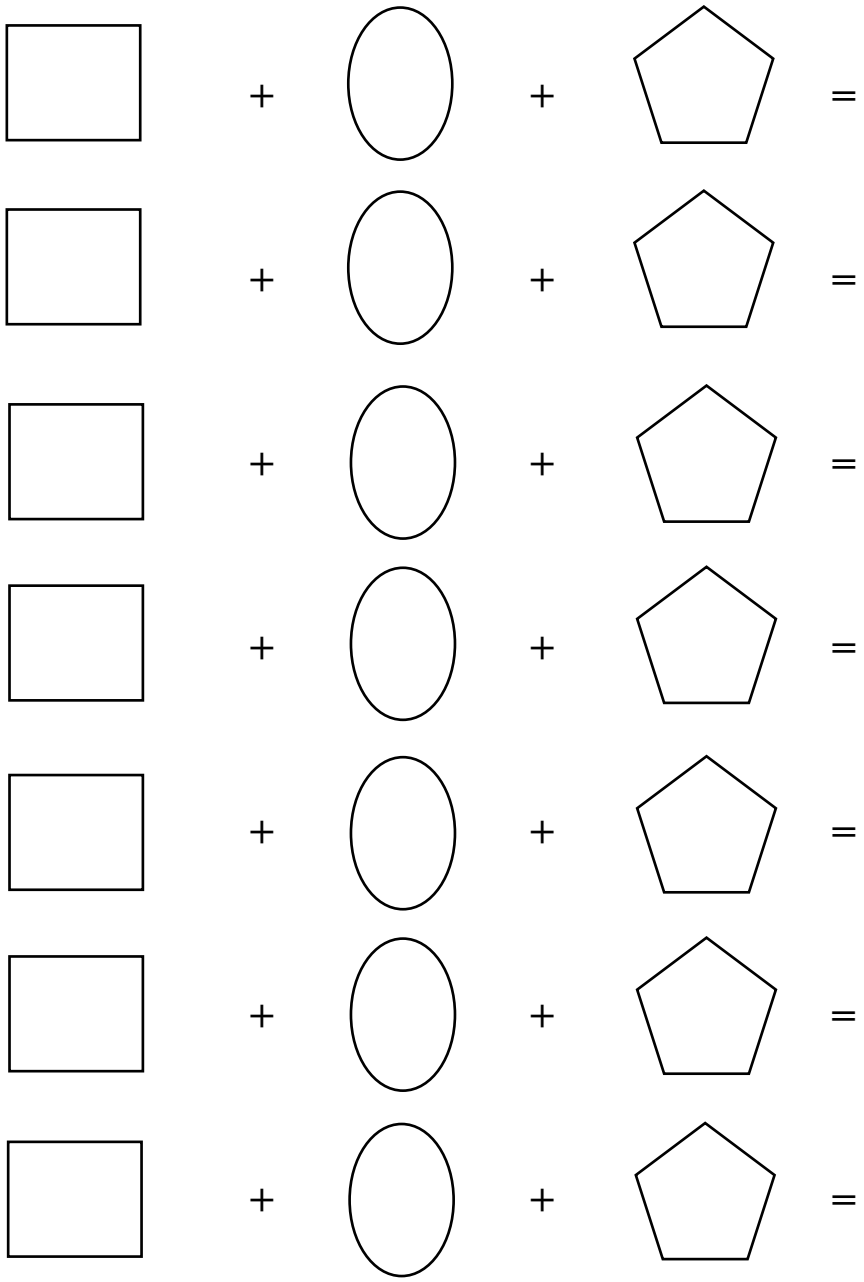

How many ways can you make 100 by adding three numbers?

© MathSphere www.mathsphere.co.uk

How many ways?

How many ways can you make ☐ by adding three numbers?

☐ + ◯ + ⬠ =

☐ + ◯ + ⬠ =

☐ + ◯ + ⬠ =

☐ + ◯ + ⬠ =

☐ + ◯ + ⬠ =

☐ + ◯ + ⬠ =

☐ + ◯ + ⬠ =

© MathSphere www.mathsphere.co.uk

Answers

Page 3 3 numbers totalling 20
Page 4 3 numbers totalling 20
Page 5 **1.** 11 **2.** 13 **3.** 8 **4.** 8 **5.** 6 **6.** 7 **7.** 7 **8.** 7
Page 6 **1.** 6 **2.** 5 **3.** 5 **4.** 4 **5.** 8 **6.** 3 **7.** 3 **8.** 3
Page 7 **1.** 15 **2.** 18 **3.** 15 **4.** 14 **5.** 13 **6.** 15 **7.** 16 **8.** 12 **9.** 15 **10.** 14 **11.** 16 **12.** 16
Page 8 **1.** 18 **2.** 19 **3.** 18 **4.** 15 **5.** 16 **6.** 14 **7.** 19 **8.** 18 **9.** 16 **10.** 18 **11.** 17 **12.** 19
Page 9 19, 18, 17, 15
Page 10 24, 22, 21, 20
Page 11 23, 21, 19, 18
Page 12 **1.** 14 **2.** 20 **3.** 15 **4.** 18 **5.** 21 **6.** 25 **7.** 21 **8.** 22
Page 13 **1.** 15 **2.** 21 **3.** 21 **4.** 24 **5.** 26 **6.** 28 **7.** 28 **8.** 24